The Variables of Renting

Student Activity

Name _____

Class _____

In this lesson you will look at a scenario of renting a video game system. You are going to rent a video system for $0.25 per hour plus $1.50 as a surcharge.

Part 1 – Number Sentences

1. If you rent the system above for 4 hours, how much will you pay? Show the number sentence you used. _____

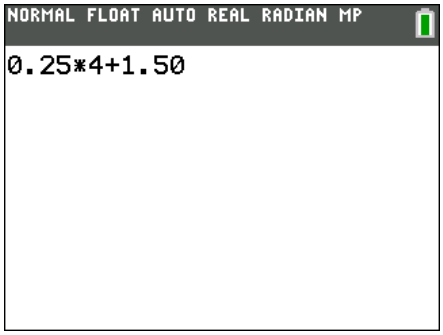

You can enter the number sentence on the TI-84 Plus to perform the calculation. For 4 hours, you would press [0] [.] [2] [5] [×] [4] [+] [1] [.] [5] [0]. Press [ENTER] to display the result.

2. What if you rented the system for 6 hours? For 8 hours? Write the number sentence for each case. _____

3. Which part of your number sentence keeps changing? What does it represent?

_____

4. How could you write a math sentence about this problem using the letter *x* to hold the place for the number of hours? _____

5. Is the number of hours the only thing that changes? If not, what else changes?

_____

6. Now, write a math sentence using *y* to hold the place of the total cost.

_____

Part 2 – Creating a Graph

Now, let's enter several *x*- and *y*-values into lists to create a scatter plot.

7. Enter the x-values in L1 and the y-values in L2 for *x*-values of 1, 2, 3, 4, 5, and 10. List the ordered pairs.

_____

_____

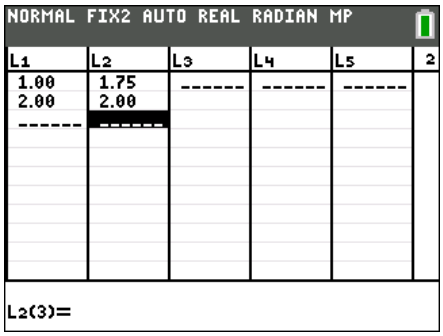

8. Set up a scatter plot as shown at the right. Then press [GRAPH] and draw the scatter plot you create of all the ordered pairs.

9.

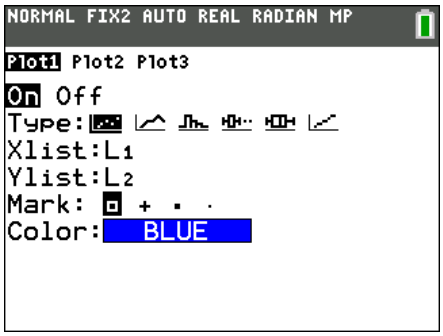

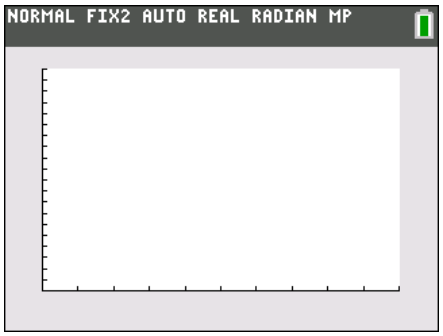

Draw a line to connect all the ordered pairs. What does this line represent? _____

_____

_____

Part 3 – Change That Shape

Finally, look at the equation that can model our rental scenario.

10. Enter the math sentence you wrote in Question 6 into Y1 (press [Y=]), and then graph (press [GRAPH]). How does the graph of the equation compare to the line drawn in Question 9?

_____

_____

11.

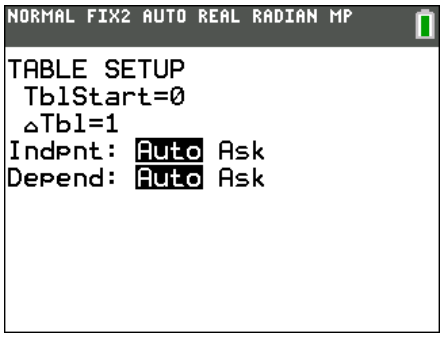

Look at a table of the function values. Press [2nd] [TBLSET] and set up the table as shown at the right. Press [2nd] [TABLE] to see the actual table of function values. How do these values compare to the list of ordered pairs from Question 7?

_____

_____

_____

12. Use the Trace feature to trace both the scatter plot and the function. Use the words continuous and discrete to describe the differences between the two.

_____

_____

_____

_____

©2013 Texas Instruments Incorporated